The Brain (A2 Only) – Questions by Topic (MCQ)

Q1.

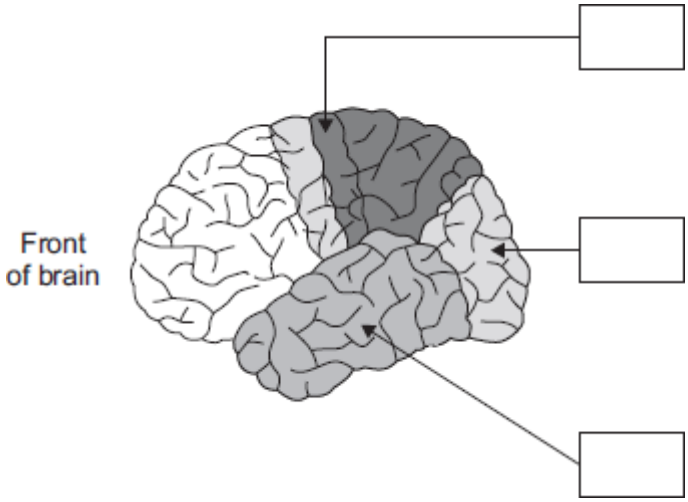

Psychologists have identified many areas of cortical specialisation in the brain. These include:

A the motor centre
B the auditory centre
C the visual centre
D the somatosensory centre.

Below is a diagram of the human brain. Identify three areas of cortical specialisation by writing **A**, **B**, **C** or **D** in each of the boxes that are provided. Use a different letter for each box.

(Total 3 marks)

Q2.

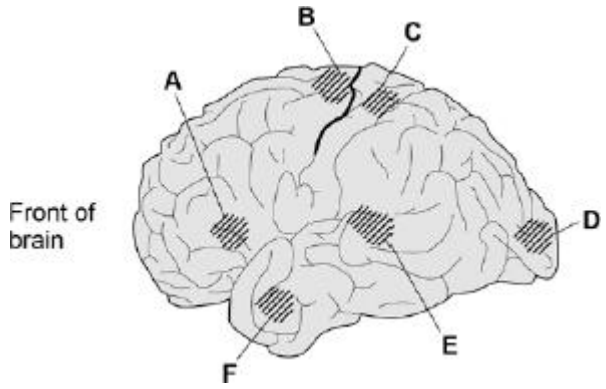

Read the item and then answer the questions that follow.

The image below shows the left hemisphere of the human brain. Six areas of cortical specialisation are labelled **A**, **B**, **C**, **D**, **E** and **F**.

Left hemisphere of the human brain

Using your knowledge of localisation of function in the brain, identify the area of cortical specialisation. Shade **one** box only for each area.

(a) Broca's area

A ○ B ○ C ○ D ○ E ○ F ○

(1)

(b) Somatosensory cortex

A ○ B ○ C ○ D ○ E ○ F ○

(1)

(c) Visual cortex

A ○ B ○ C ○ D ○ E ○ F ○

(1)

(d) Wernicke's area

A ○ B ○ C ○ D ○ E ○ F ○

(1)

(e) Motor corte

A ○ B ○ C ○ D ○ E ○ F ○

(1)

(Total 5 marks)